Name: _____ Date: _____

Picnic problems

Solve addition and subtraction missing number problems

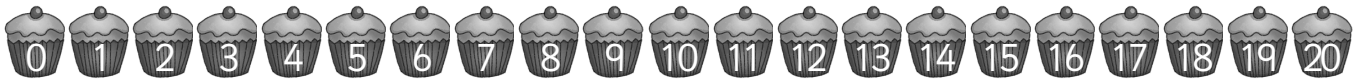

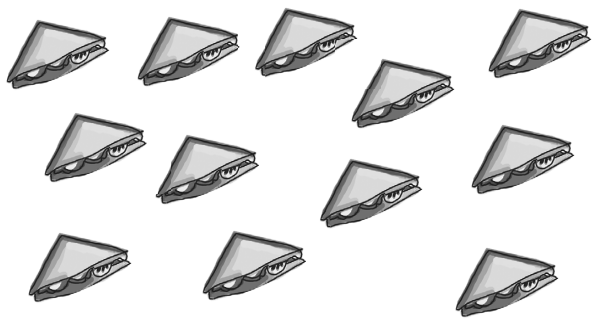

8 + ☐ = 12

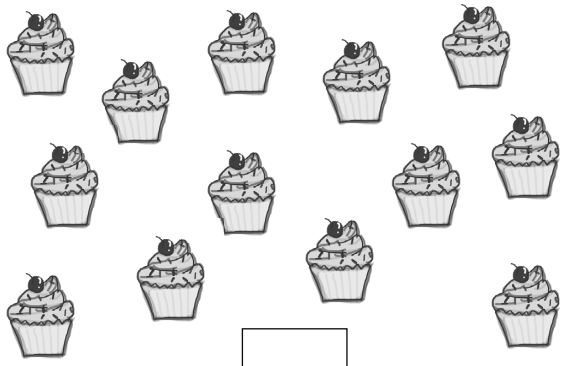

13 – ☐ = 8

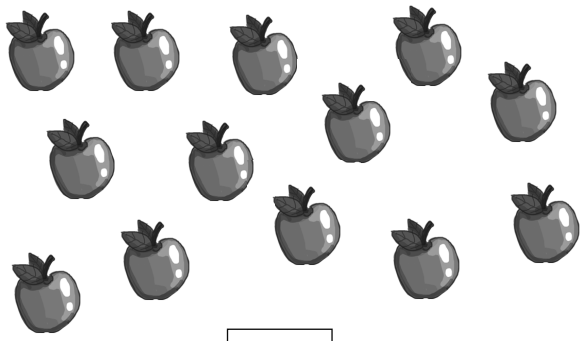

9 + ☐ = 13

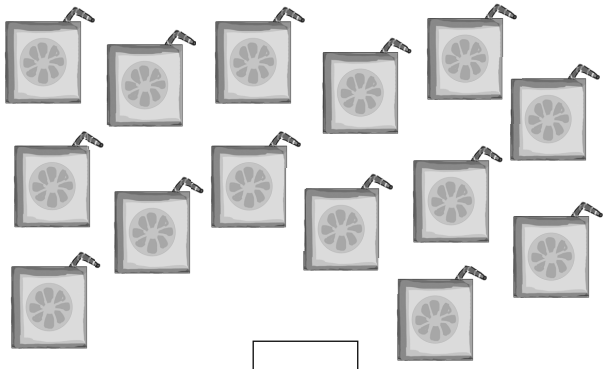

14 – ☐ = 9

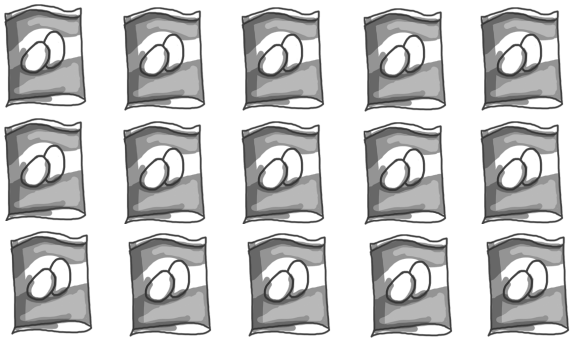

10 + ☐ = 15

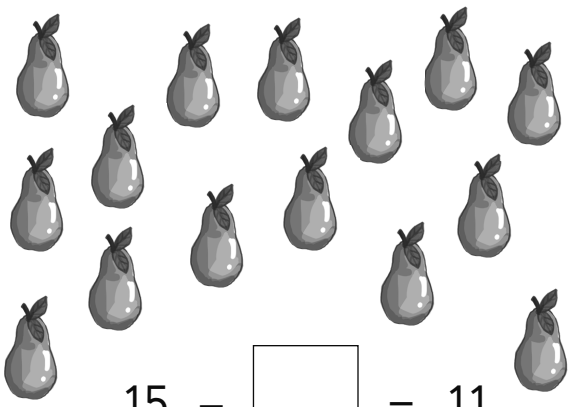

15 – ☐ = 11

Teacher's notes

Children use the number track and picnic items to find the missing number in each addition or subtraction calculation.

© HarperCollins*Publishers* Ltd. 2014