Finding function machines 1

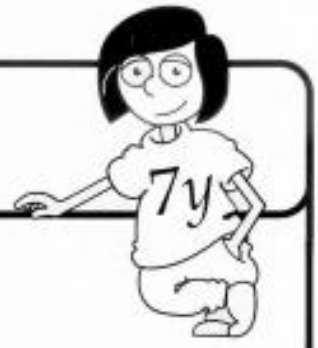

Resource sheet 6b

Try to find the two-stage function machines for these sets of input and output numbers.

Input numbers	Function machine	Function machine	Output numbers
1 2 3 4			4 6 8 10
1 2 3 4			1 5 9 13
1 2 3 4			5 7 9 11
1 2 3 4			3 8 13 18
4 2 1 3			11 5 2 8