Counting in 2s, 5s, 10s

Learning Outcome: To count forwards and backwards in 2s, 5s and 10s.

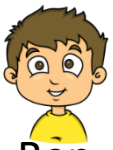

Fill in the missing numbers.

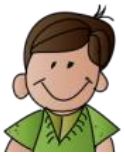

Ben

	20			50		

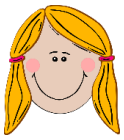

Harry

		6			12	

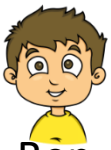

Willow

	10				30	

Who is counting up in 5s?

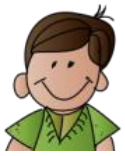

Ben

		40			55	

Harry

	43			73		

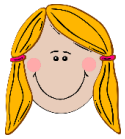

Willow

	12			18		

Who is counting back in 10s?

Comments

no help	
some help	
1-1	