# Finding outputs

Resource sheet 1a

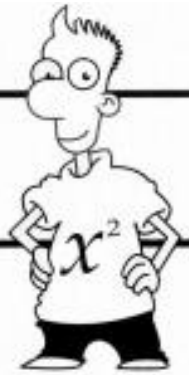


| Input numbers | Function machine | Output numbers |
|---|---|---|
| 3<br>7<br>56<br>168 | +29 | |
| 7<br>19<br>63<br>109 | −6 | |
| 40<br>59<br>100<br>276 | x 3 | |
| 7<br>23<br>99<br>503 | x 9 | |
| 30<br>51<br>150<br>999 | ÷ 3 | |

**Challenge**

Now invent some function machines and input numbers for your partner to work out the output numbers. See how tough you can make it.