1 Read the time on the first clock.
Then draw hands on the second clock to show the new time.

a) 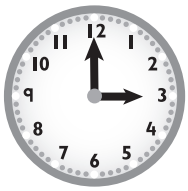

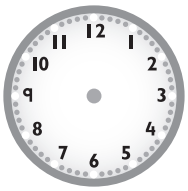

1 hour later

b) 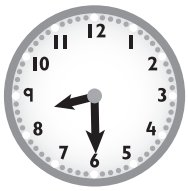

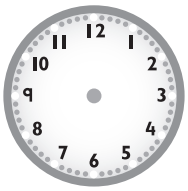

1 hour earlier

c) 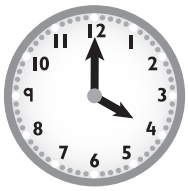

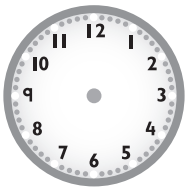

$\frac{1}{2}$ hour earlier

1
6 marks

2 How many hours have passed between each pair of clocks?

a) 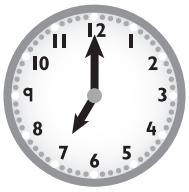 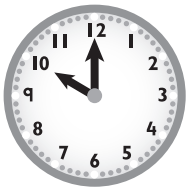 _____ hours

b) 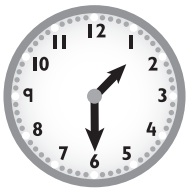 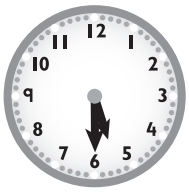 _____ hours

c) 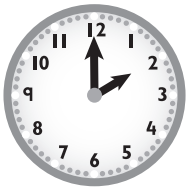 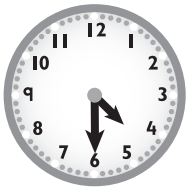 _____ hours

2
3 marks

3

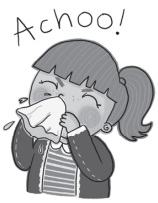

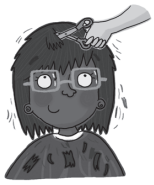

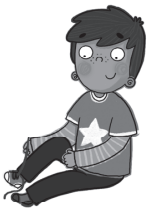

Draw lines to match each amount of time to the picture of something that takes about that long.

hour

minute

second

3
1 mark

© HarperCollins*Publishers* Ltd. 2014